INDIAN SCHOOL NIZWA - ASSESSMENT

MATHEMATICS

Ch -7 jugs and mugs

Name :_____ Date _____ Class: II Sec: ___

Measuring Volume

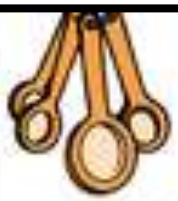

Estimate the volume each object can hold. Then find the actual amount that each container or one similar can hold.

Item	Estimate	Actual Volume
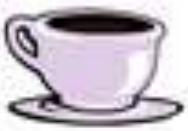		
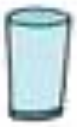		
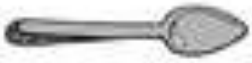		
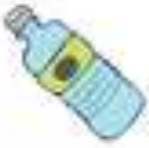		
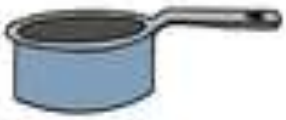		
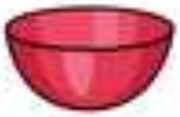		

Copyright 2006-2009 Education.com

Created by: education.com
www.education.com/worksheets

Tick (✓) the containers that hold more water n cross (X) the containers that hold less water. Fill in the blanks with **more** or **less** in the spaces provided.

	Object A	Object B	More or less
1	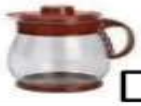 ☐	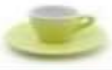 ☐	The jug has _____ water but the cup has _____ water.
2	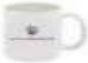 ☐	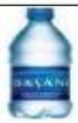 ☐	The mug has _____ water but the bottle has _____ water.
3	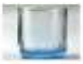 ☐	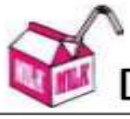 ☐	The glass has _____ water but the carton has _____ water.
4	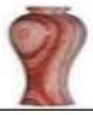 ☐	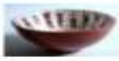 ☐	The flower vase holds _____ water than the bowl.
5	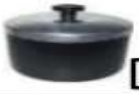 ☐	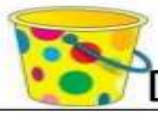 ☐	The pail holds _____ water than the pot.

CIRCLE WHICH CONTAINER HOLDS THE MOST

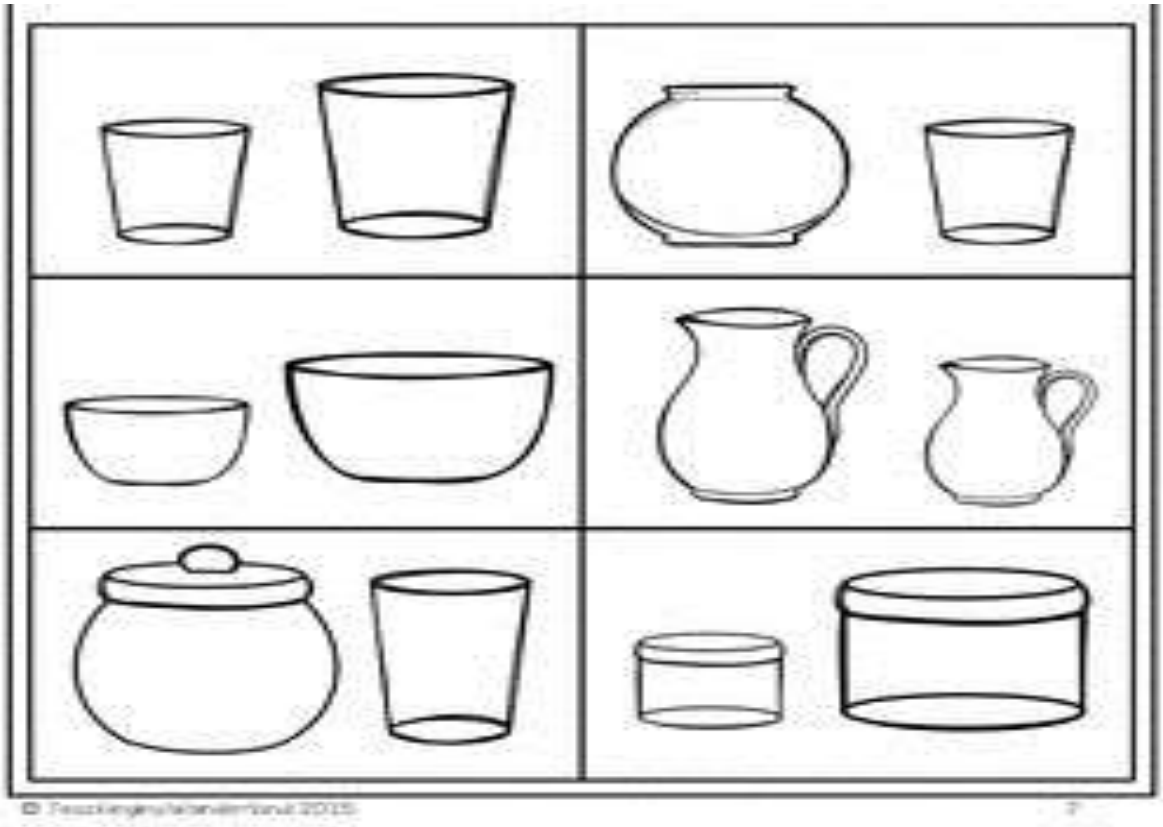